Name _____ Date _____

TI: ECOLOGY – Population Dispersions

1.

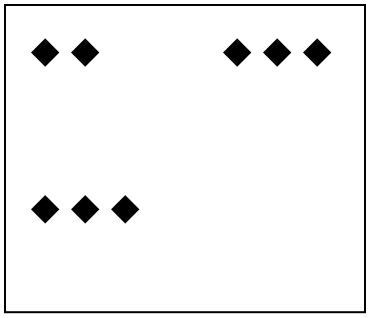

Name each of the following population dispersions and give an example of each.

a.

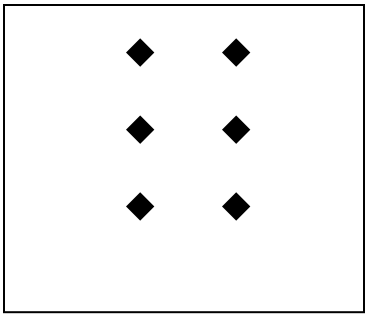

ex.

b.

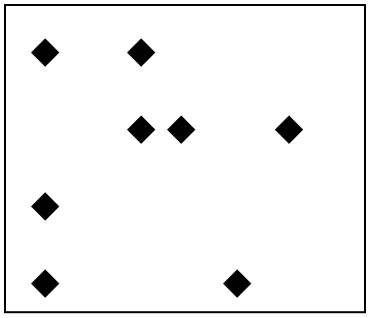

ex.

c.

ex.

2.

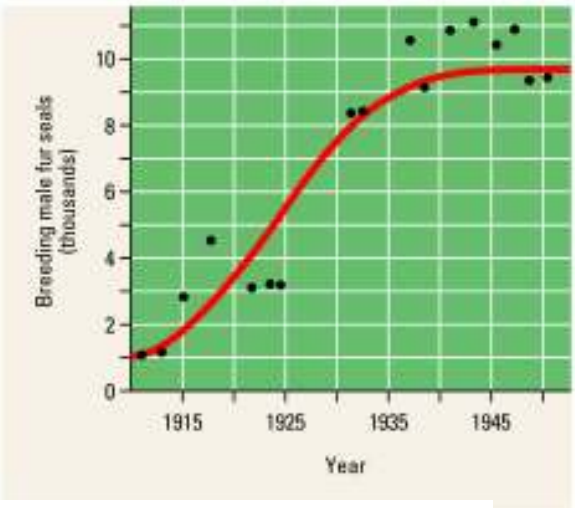

Label and explain each of the following population growth models.

a.

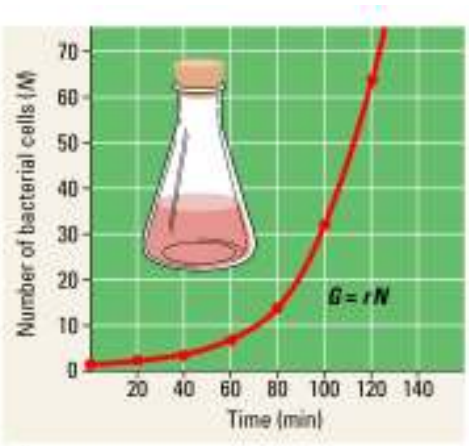

Explain _____

_____

_____

b.

Explain _____

_____

_____